Add and write the total in the space provided

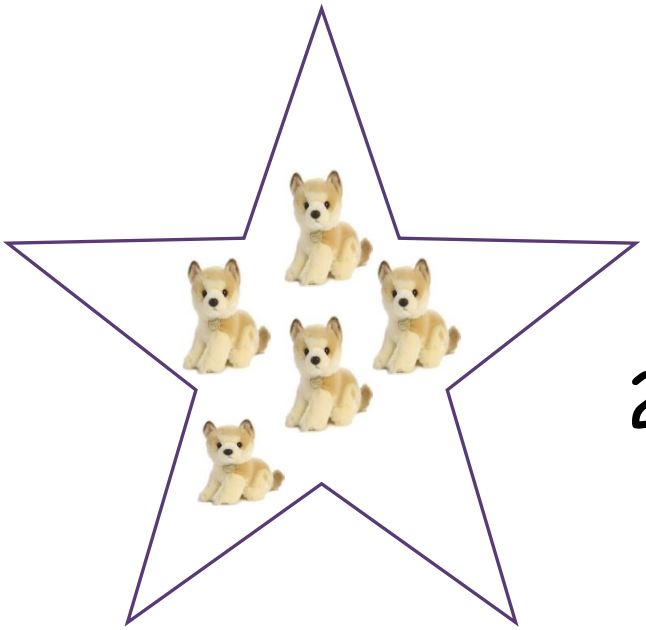

2+3 = ☐

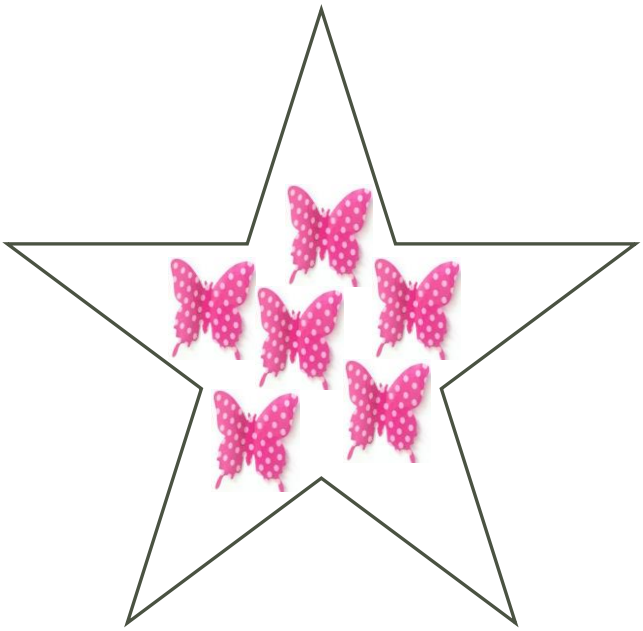

3+3 = ☐

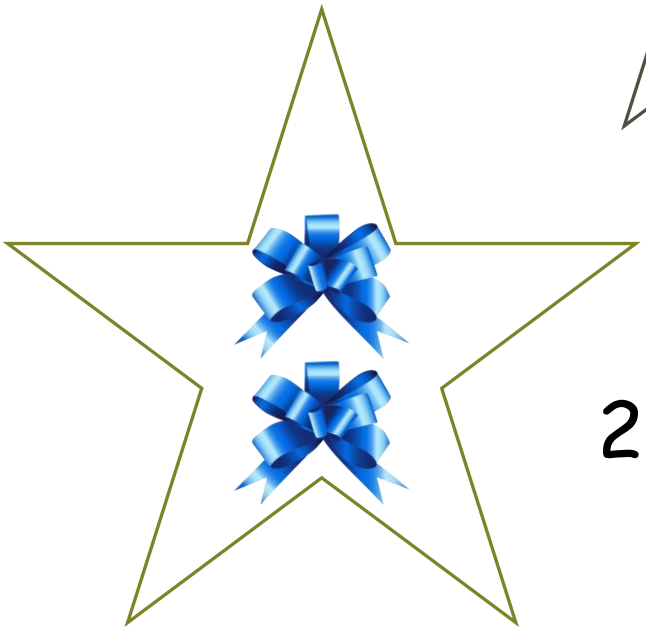

2+0 = ☐