Count , Add and write the missing numbers in the space provided

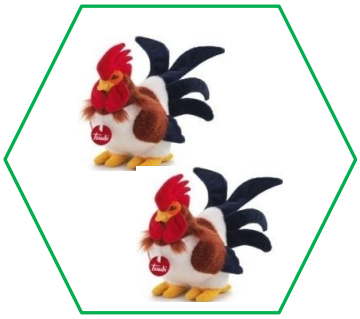

+

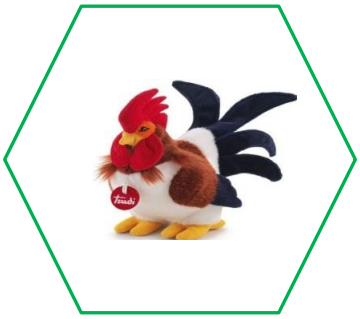

=

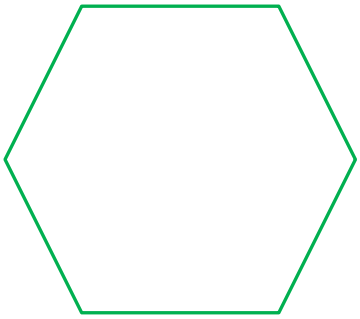

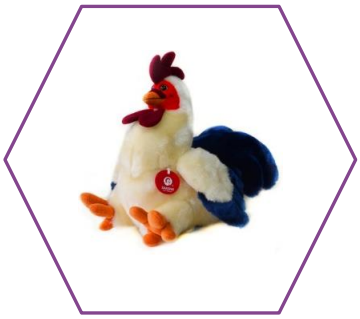

+

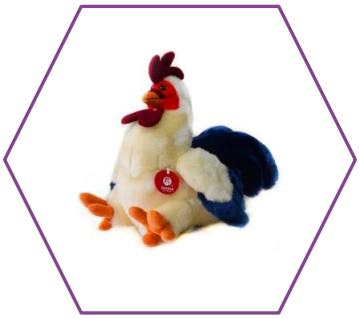

=

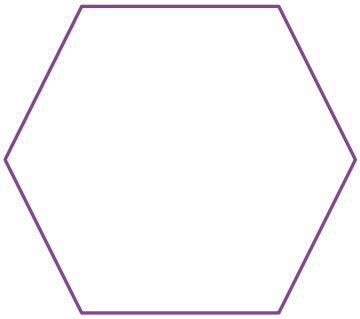

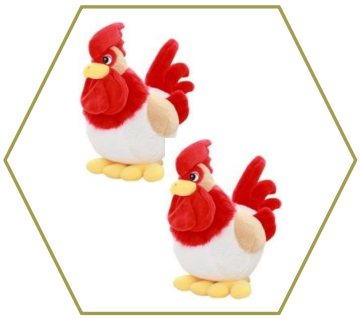

+

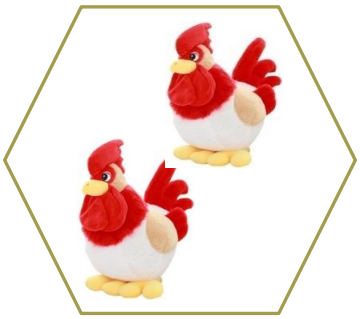

=

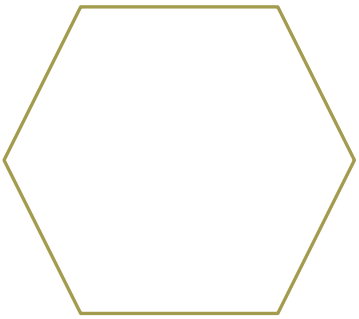