Add and write the total in the space provided

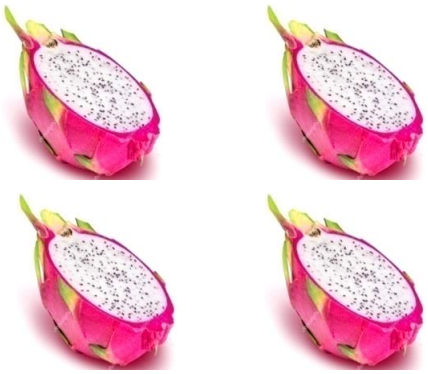

2+2 =

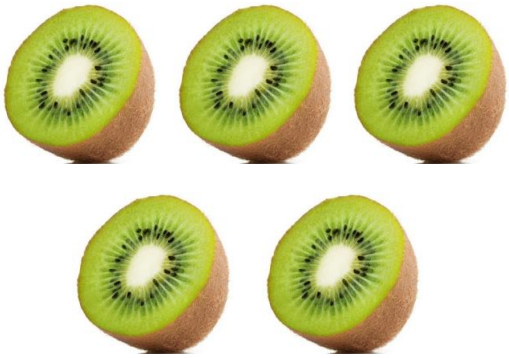

3+2 =

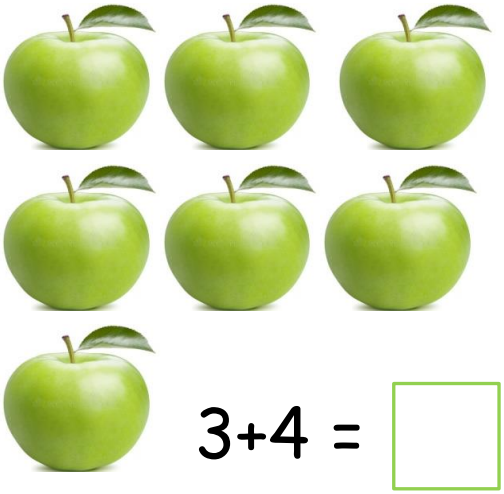

3+4 =

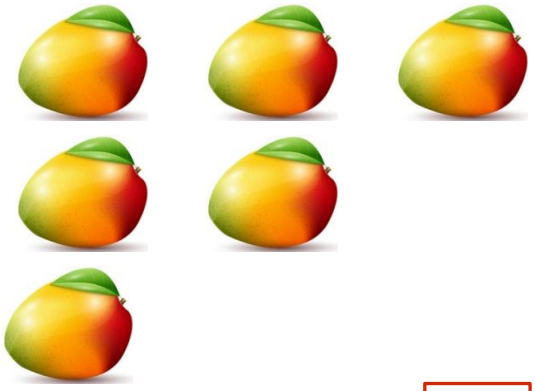

3+3 =

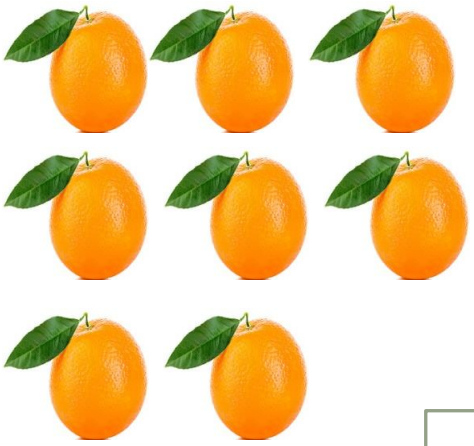

4+4 =

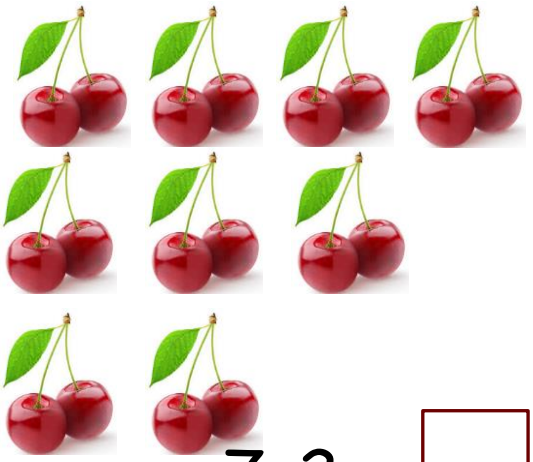

7+2 =