Add and write the total in the space provided

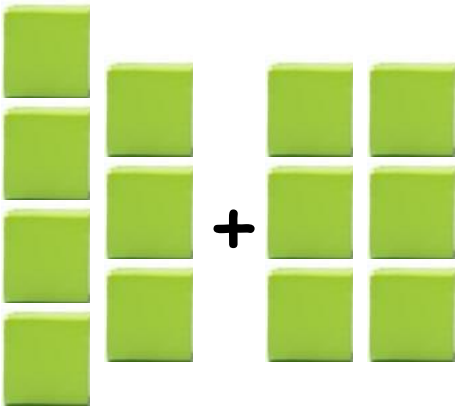

+ = 7 + 6 =

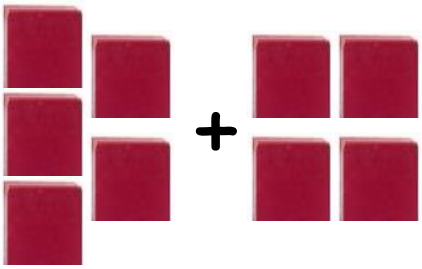

+ = 5 + 4 =

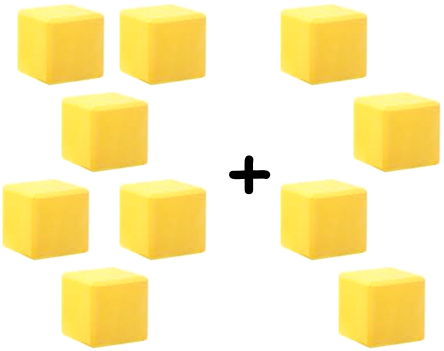

+ = 6 + 4 =

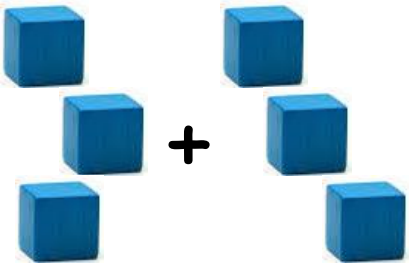

+ = 3 + 3 =