Place Value Worksheets for First Grade

Nishkal Tiwari

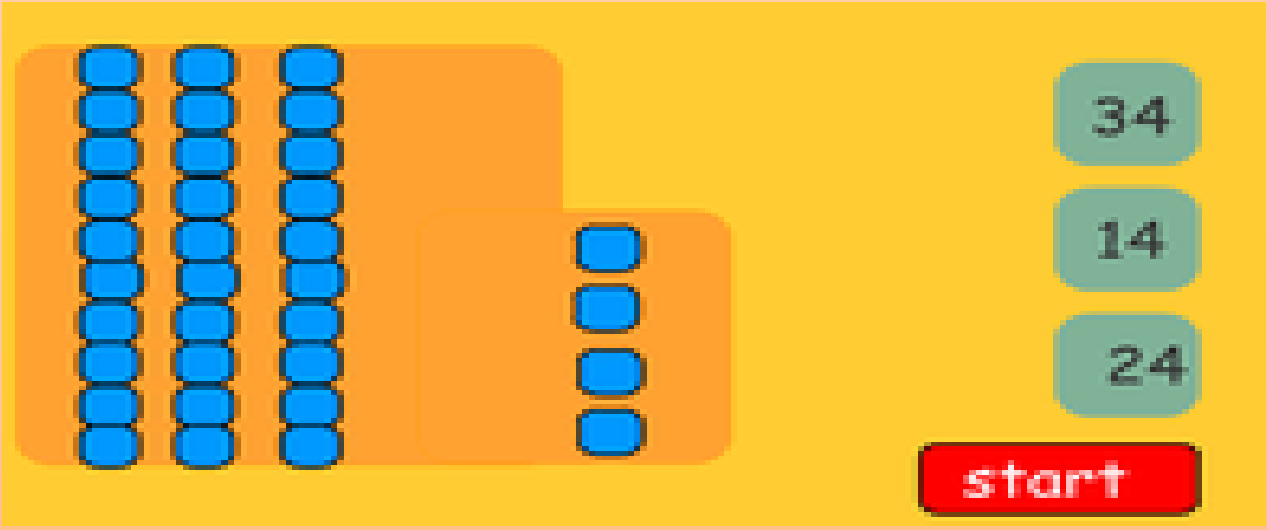

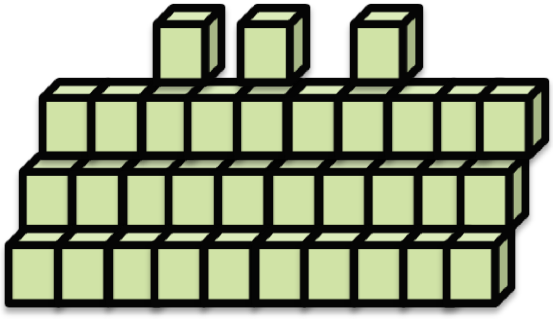

Find the number – each stair has 10 cubes and some loose cubes. Count cubes and circle the correct answer.

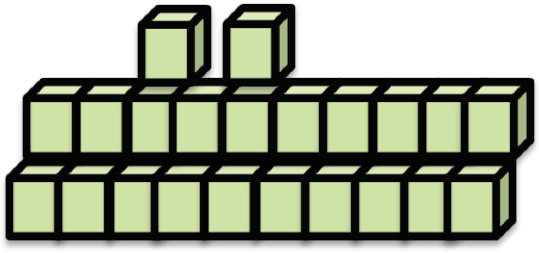

32 31 42 12

__tens and __ ones

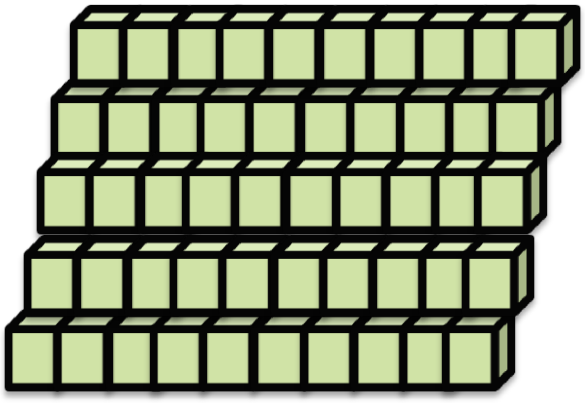

12 20 24 22

__tens and __ ones

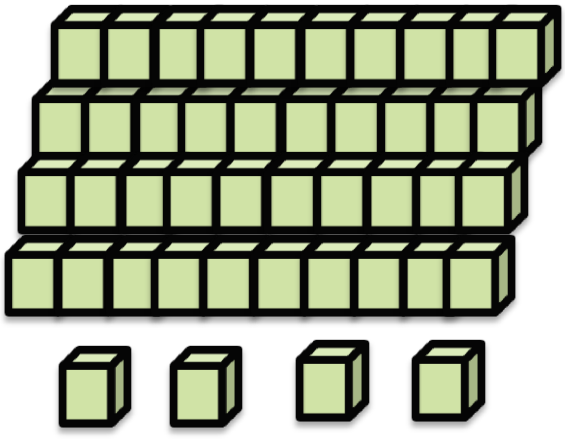

30 41 50 60

__tens and __ ones

45 47 55 44

__tens and __ ones

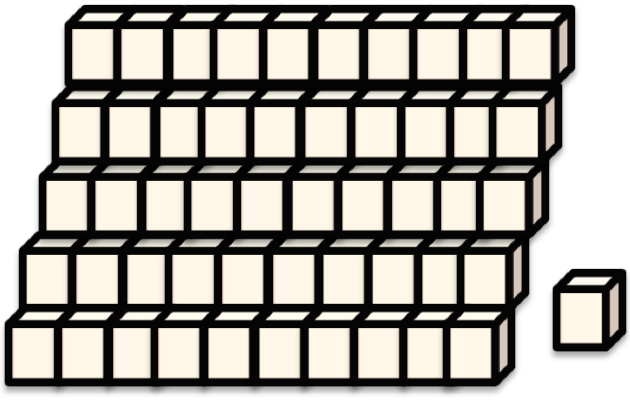

Find the number – ecah stair has 10 cubes and some loose cubes. Count cubes and circle the correct answer.

50 51 49 60

__tens and __ ones

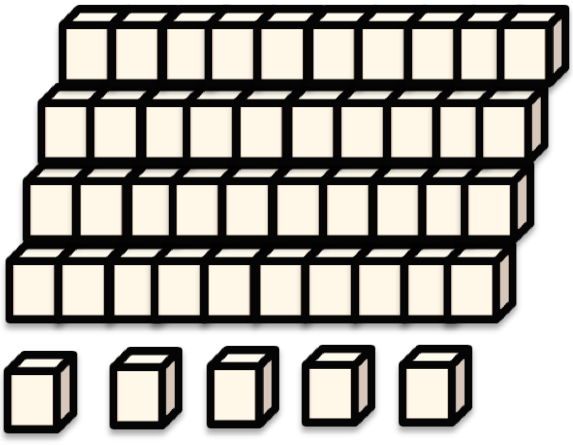

41 44 45 47

__tens and __ ones

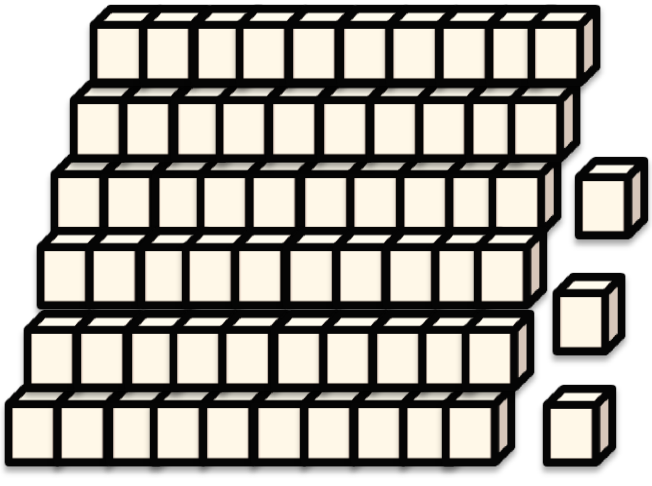

62 63 64 65

__tens and __ ones

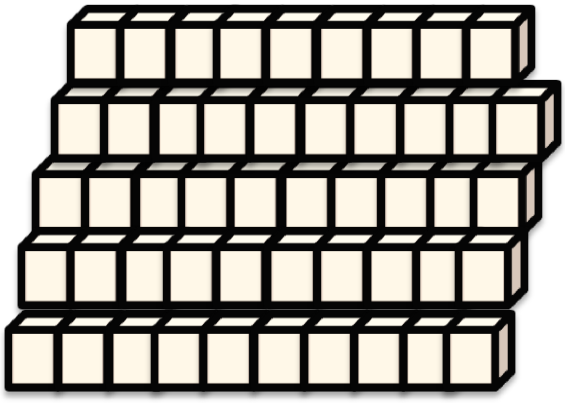

45 47 48 49

__tens and __ ones

Group by 10 and find the number

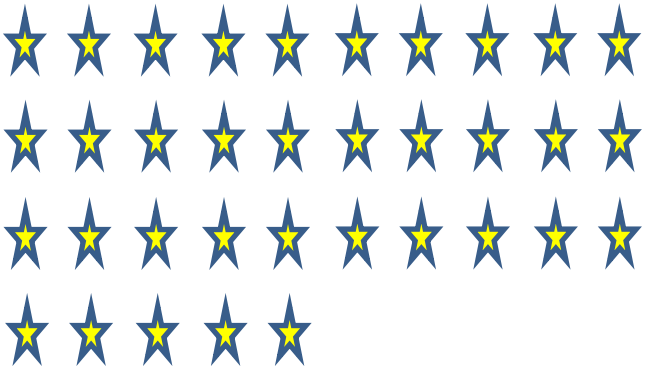

Tens	Ones

The number is

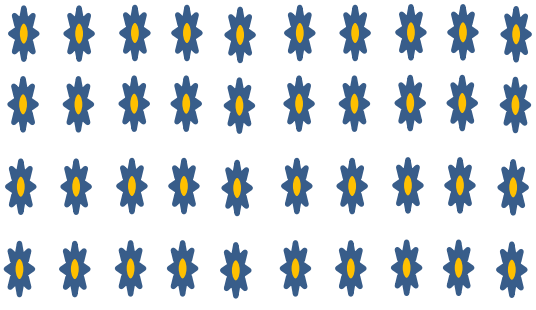

Tens	Ones

The number is

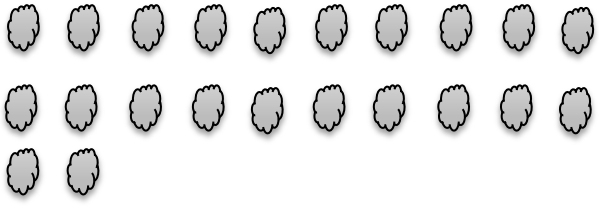

Tens	Ones

The number is

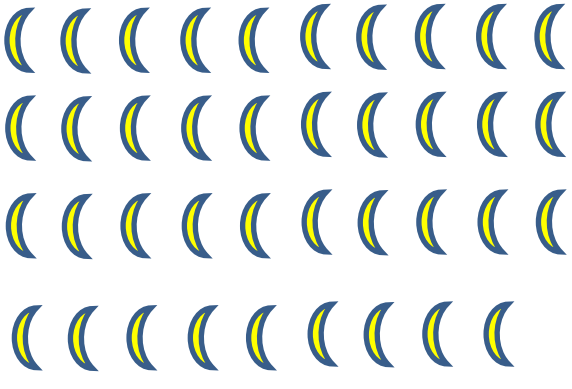

Tens	Ones

The number is

Group by 10 and find the number

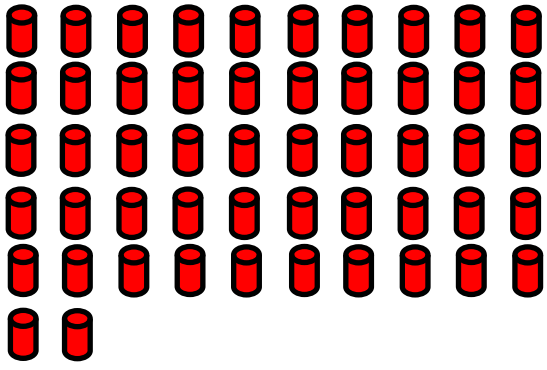

Tens	Ones

The number is

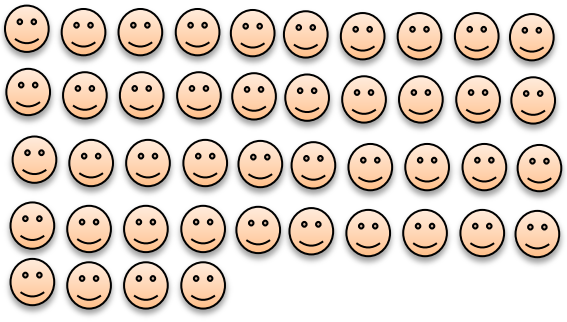

Tens	Ones

The number is

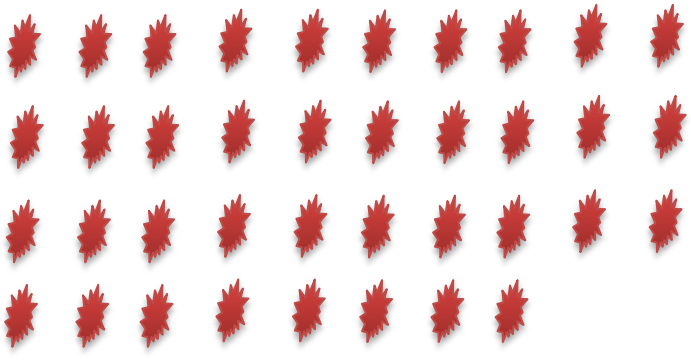

Tens	Ones

The number is

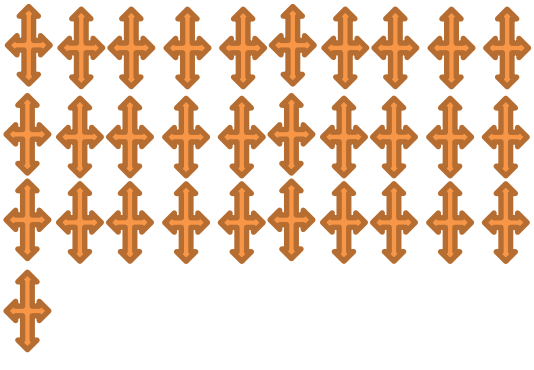

Tens	Ones

The number is