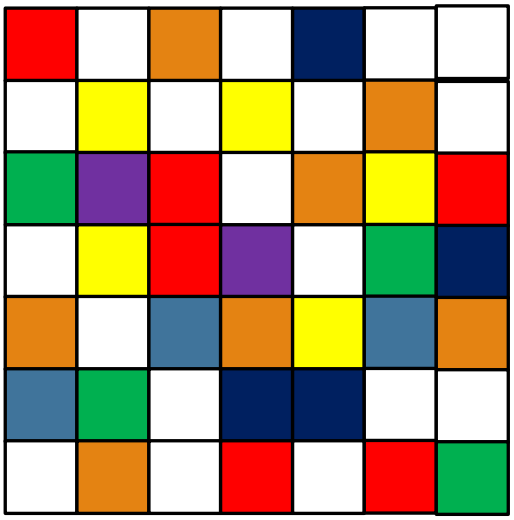

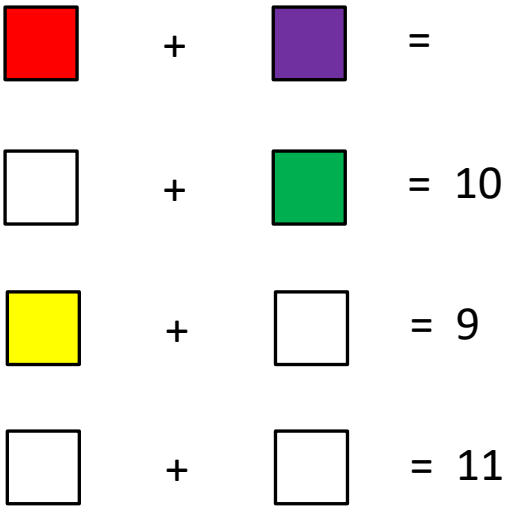

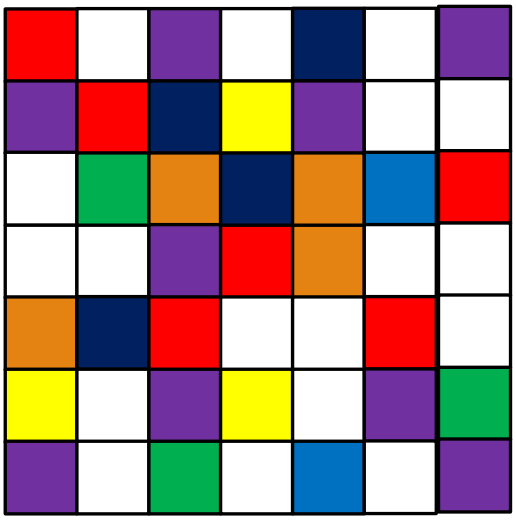

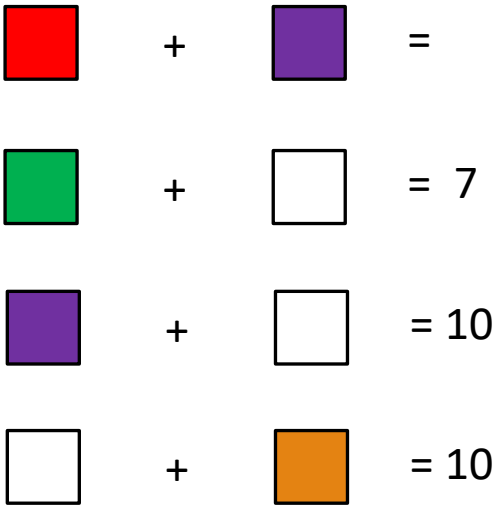

See the pattern and answer the question